Name _____

Farm Animal Graphing Fun

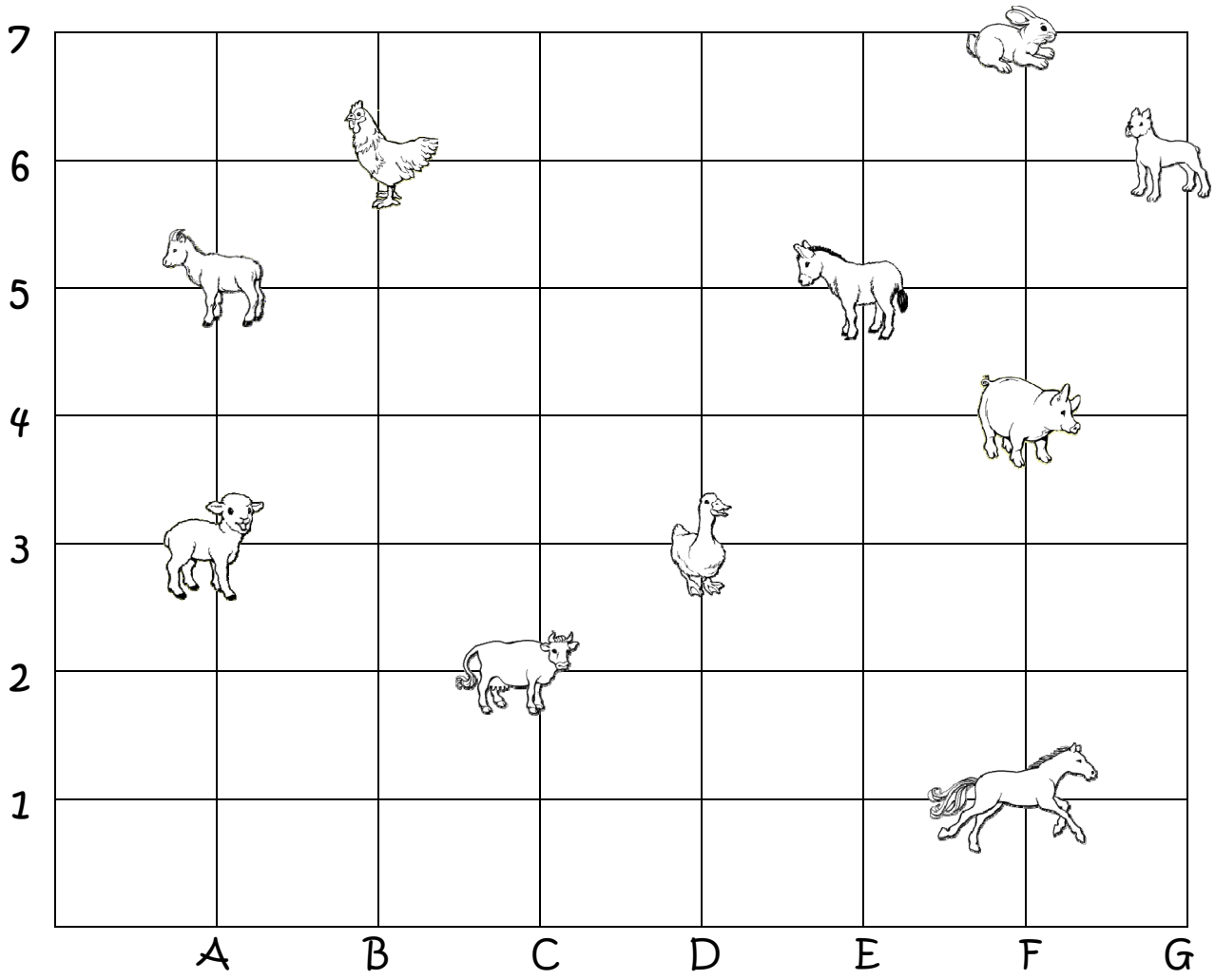

Find the farm animals on the graph and write the coordinates as shown.

1. 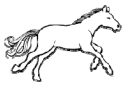 is at F, 1
2. 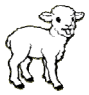 is at _____, _____
3. 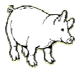 is at _____, _____
4. 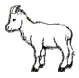 is at _____, _____
5. 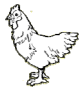 is at _____, _____
6. 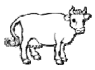 is at _____, _____
7. 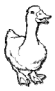 is at _____, _____
8. 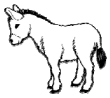 is at _____, _____
9. 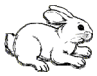 is at _____, _____
10. 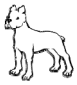 is at _____, _____

Copyright ©2011 T. Smith Publishing. All rights reserved.

www.tlsboks.com

Graphics ©2011 JupiterImages Corp.

Farm Animal Graphing Fun
Answer Key

Farm Animal Graphing Fun

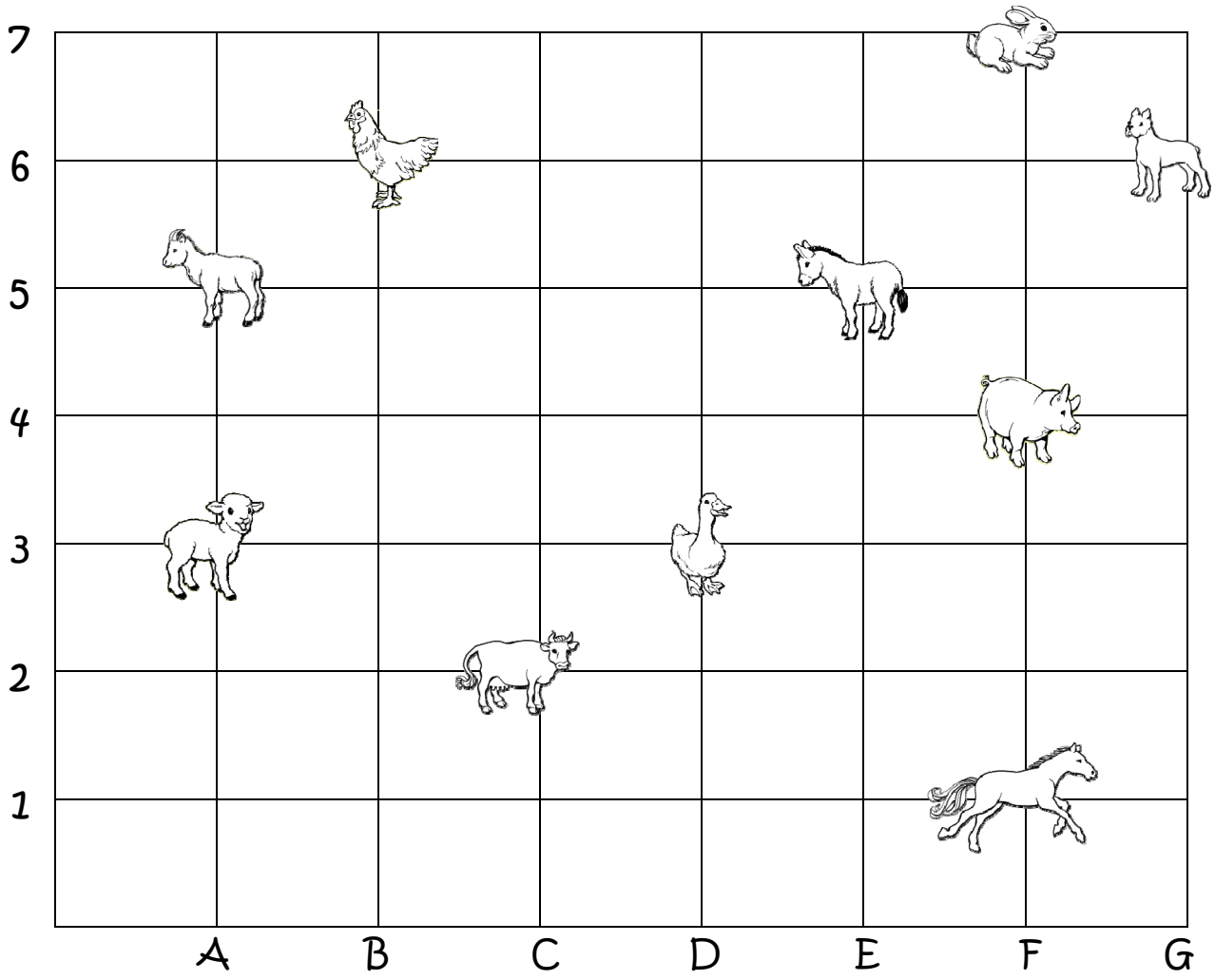

Find the farm animals on the graph and write the coordinates as shown.

1. 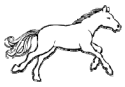 is at F, 1
2. 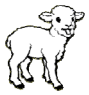 is at A, 3
3. 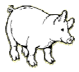 is at F, 4
4. 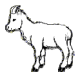 is at A, 5
5. 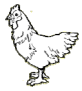 is at B, 6
6. 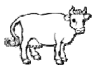 is at C, 2
7. 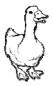 is at D, 3
8. 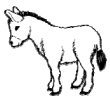 is at E, 5
9. 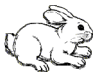 is at F, 7
10. 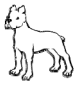 is at G, 6

Copyright ©2011 T. Smith Publishing. All rights reserved.

www.tlsboks.com

Graphics ©2011 JupiterImages Corp.